Prénom :

Date :

# Les doubles jusqu'à 10

Calcul

**1.**

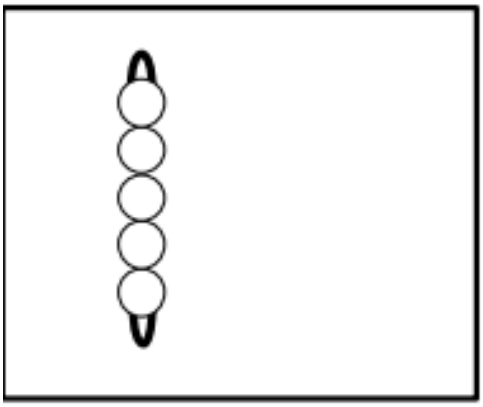

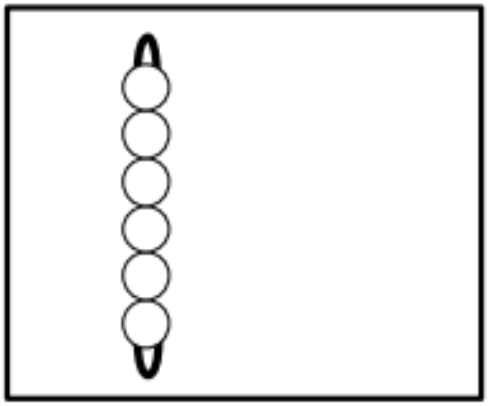

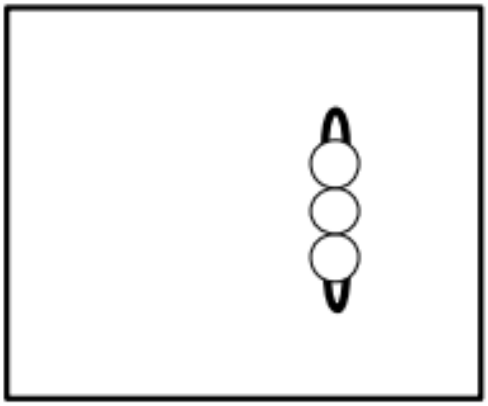

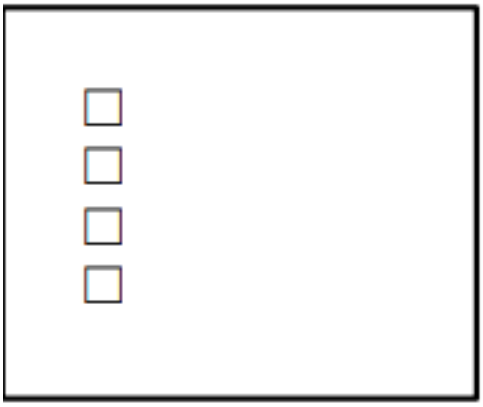

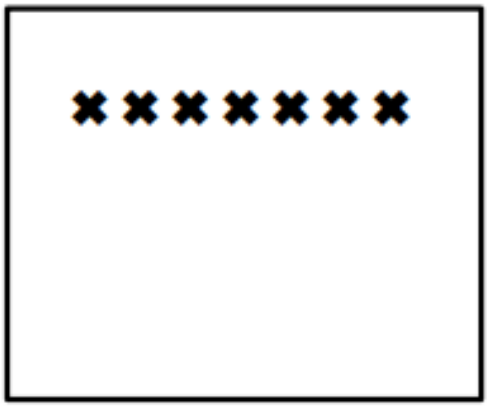

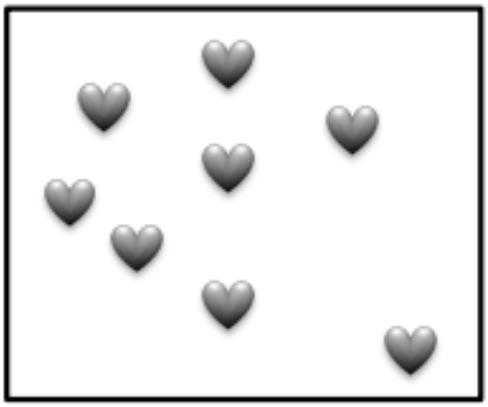

**Dessine** *le double de chaque quantité :*

**2. Dessine** *le double et* **écris** *l'écriture mathématique :*

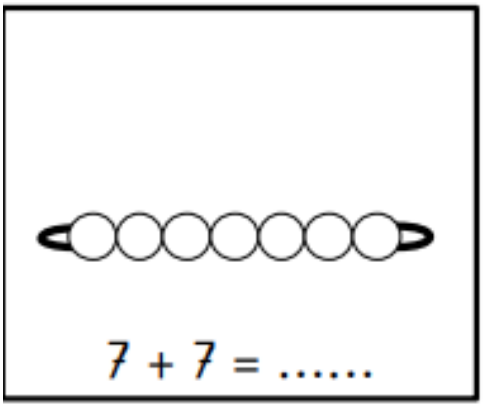

7 + 7 = .....

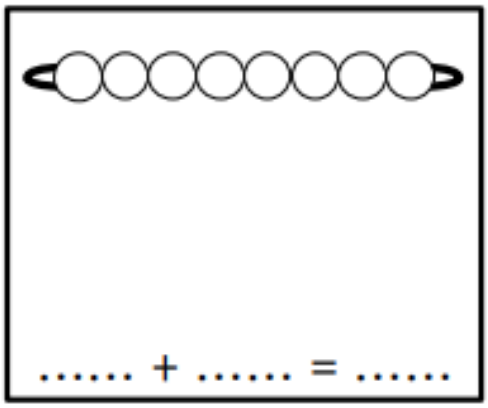

..... + ..... = .....

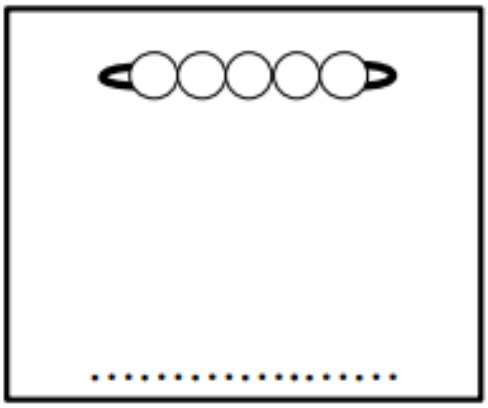

.....

**3. Calcule :**

4 + 4 = .....

6 + 6 = .....

2 + 2 = .....

1 + 1 = .....

3 + 3 = .....

7 + 7 = .....

9 + 9 = .....

5 + 5 = .....

8 + 8 = .....