Prénom :

Date :

# Les doubles jusqu'à 5

Calcul

**1.**

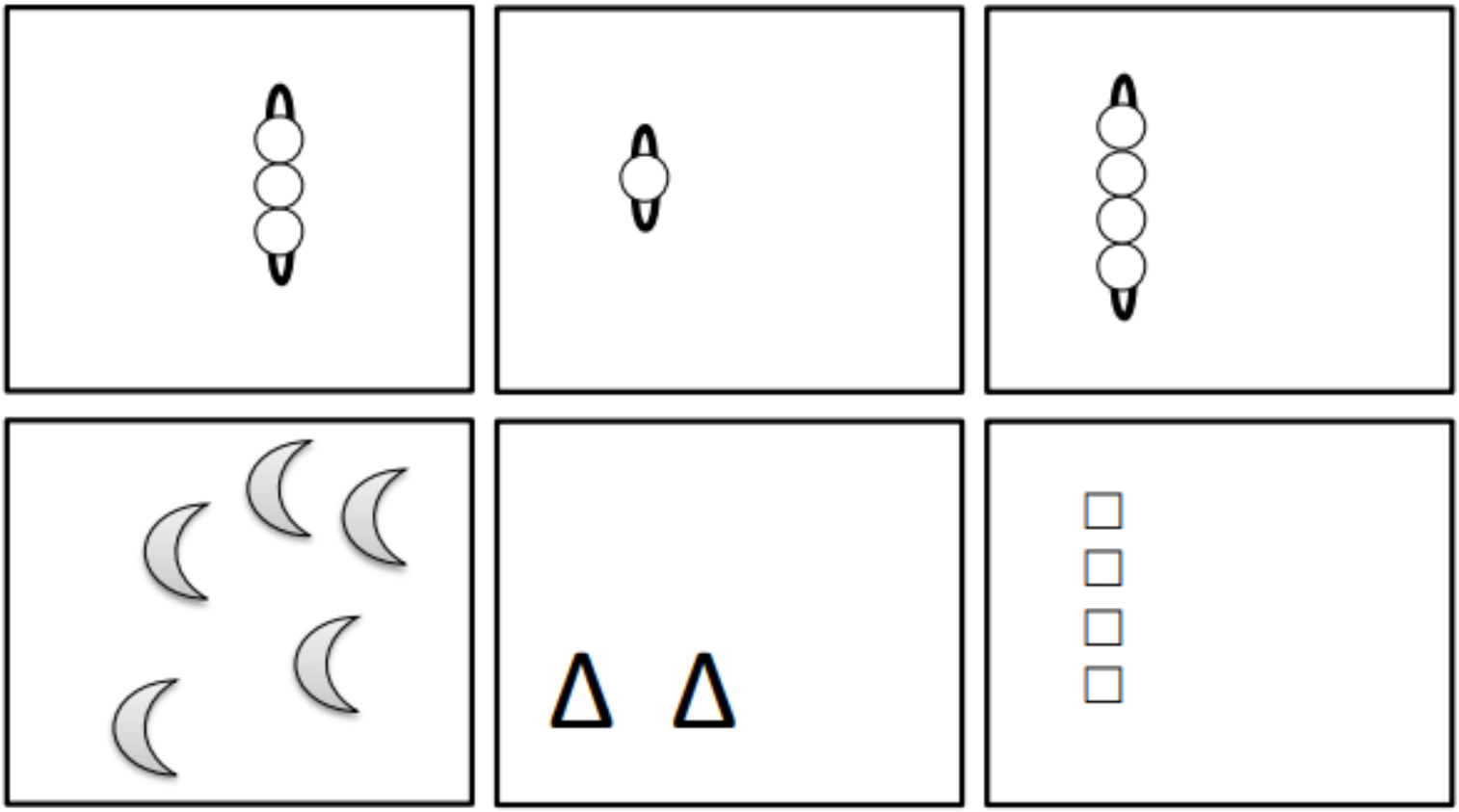

**Dessine** *le double de chaque quantité :*

**2.**

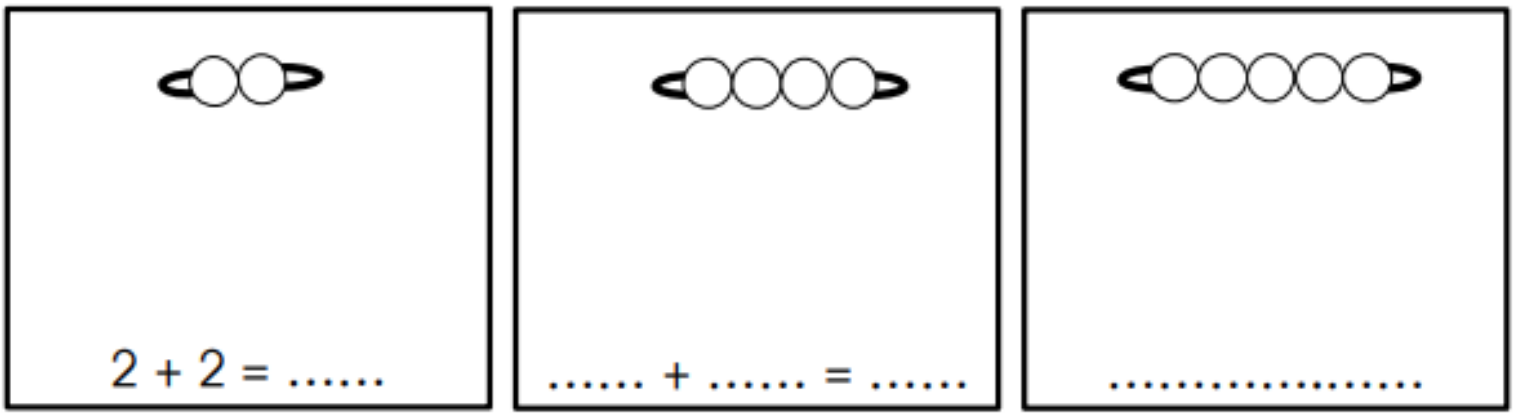

**Dessine** *le double et* **écris** *l'écriture mathématique :*

2 + 2 = .....

..... + ..... = .....

.....

**3. Complète :**

4 + 4 = .....

3 + 3 = .....

2 + 2 = .....

1 + 1 = .....

5 + 5 = .....

Le double de 3 est .....

Le double de 4 est .....